Zahlen

Vorschule

Name: .....

1 Wie viele Tiere zählst du? Umkreise.

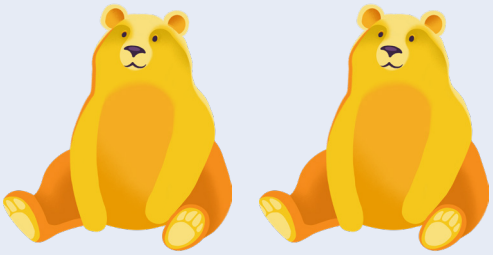

1 4 2

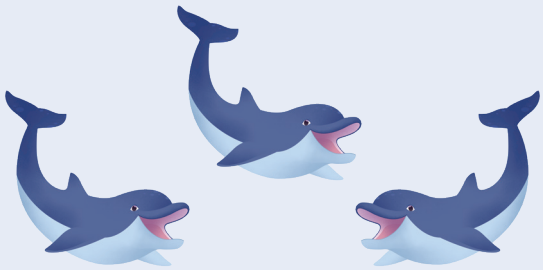

3 5 2

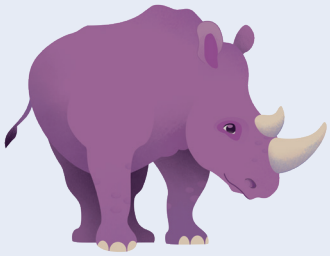

4 2 1

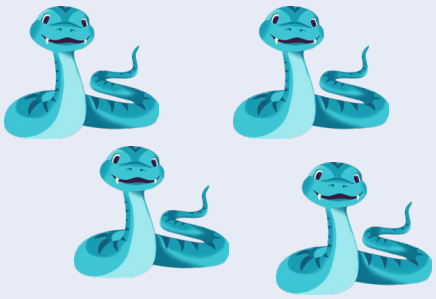

4 2 3

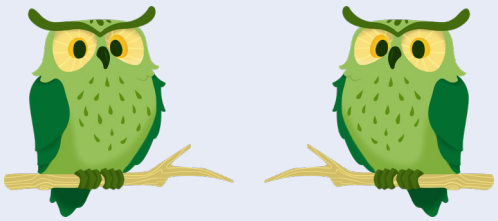

4 3 2

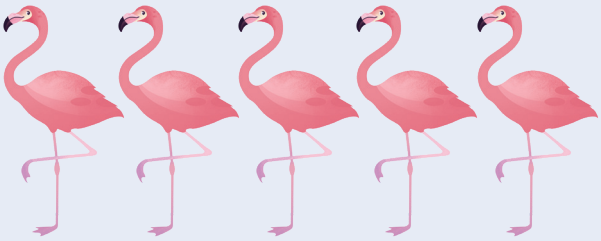

5 4 2

Antworten
Zahlen

Vorschule

Name: .....

1 Wie viele Tiere zählst du? Umkreise.

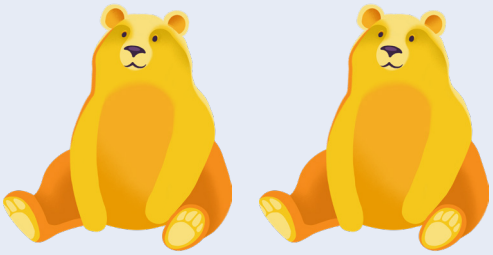

1 4 2

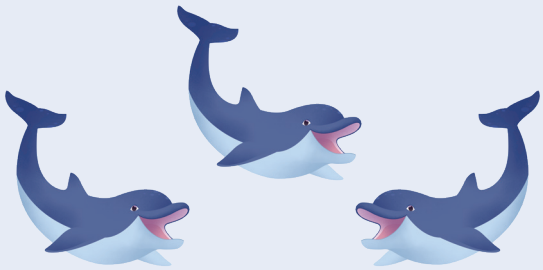

3 5 2

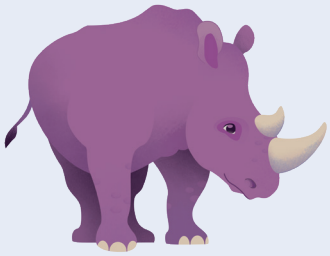

4 2 1

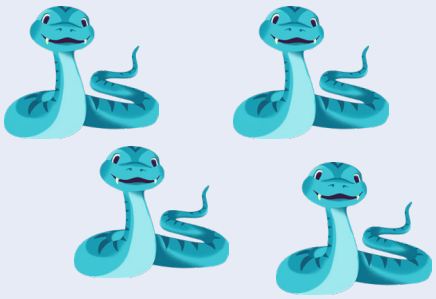

4 2 3

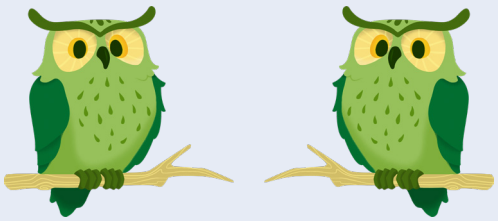

4 3 2

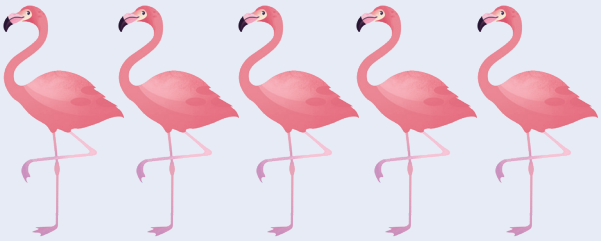

5 4 2