Zahlen

Vorschule

Name: .....

1

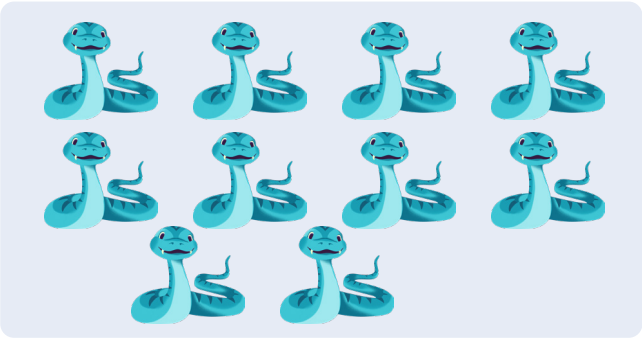

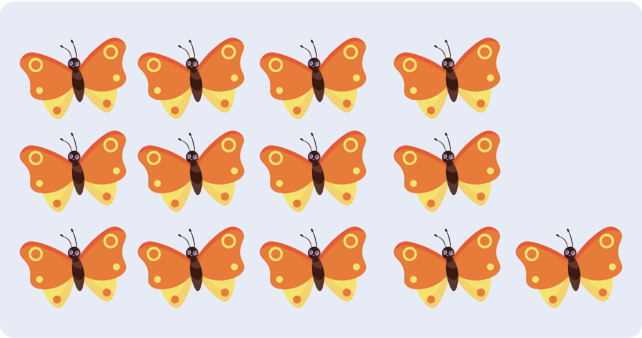

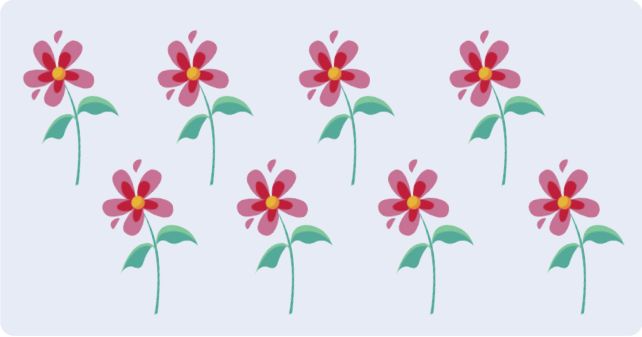

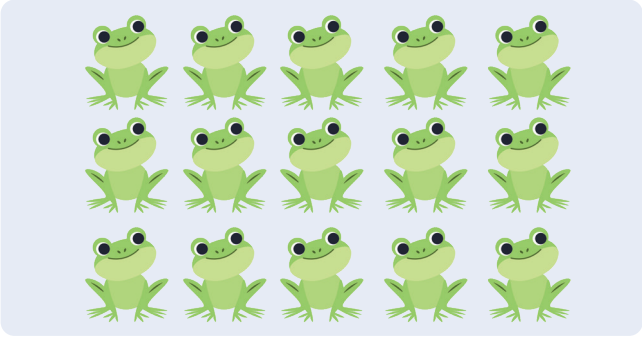

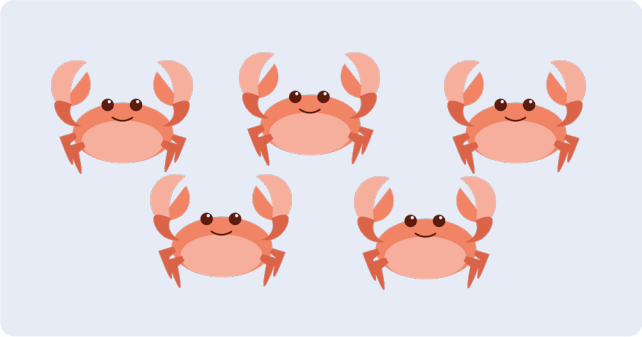

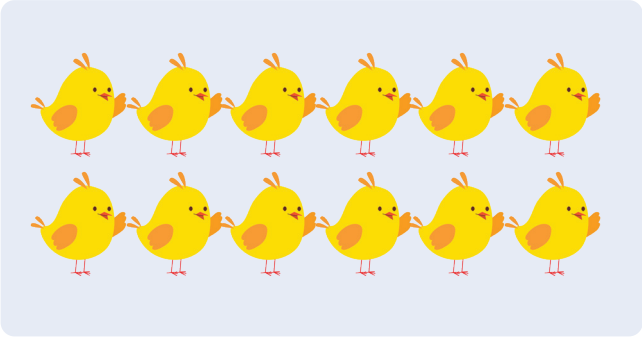

Zähle und schreibe auf.

Antworten
Zahlen

Vorschule

Name: .....

1 Zähle und schreibe auf.

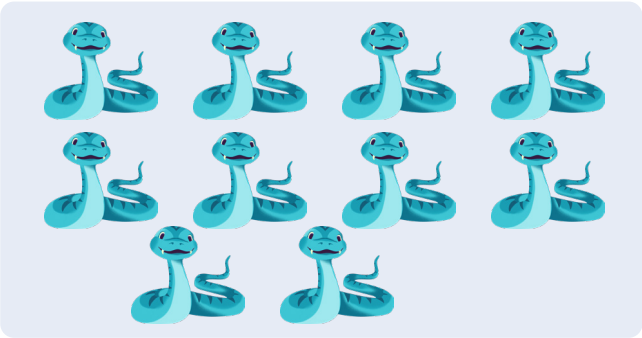

10

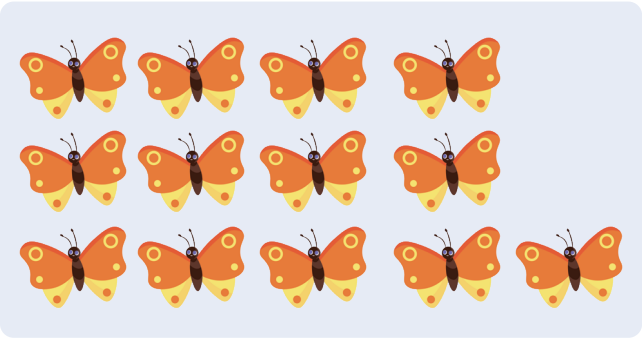

13

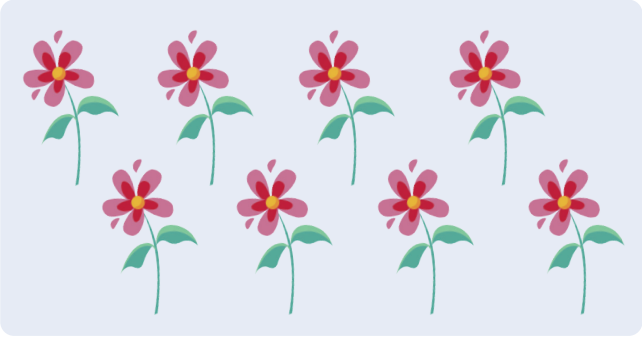

8

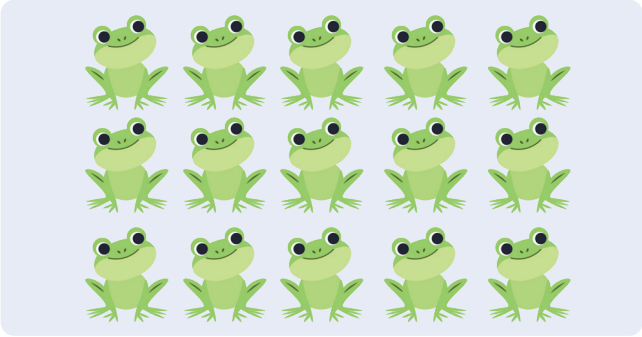

15

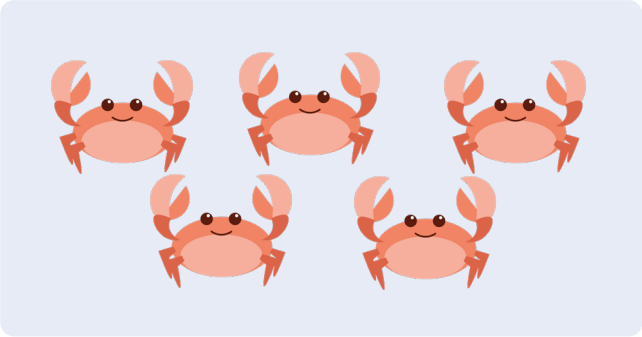

5

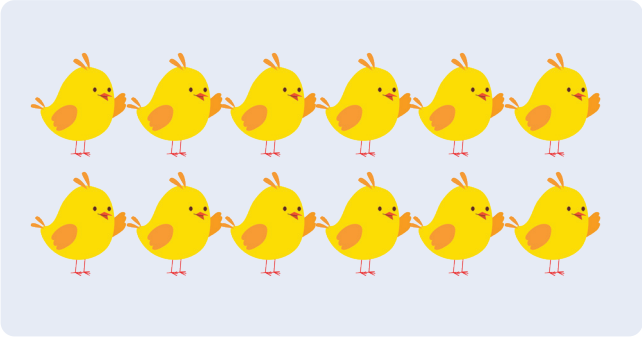

12