Zahlen

Vorschule

Name: .....

1 Zähle die Würfelaugen und schreibe die Zahl auf.

7

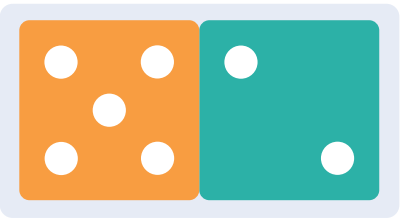

....

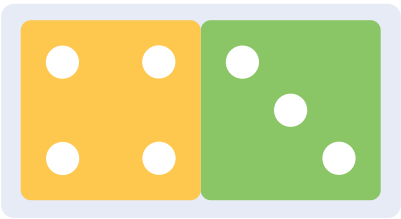

....

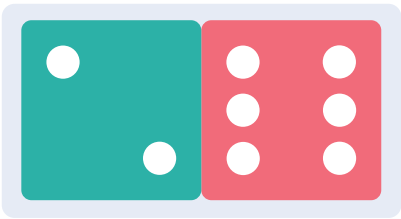

....

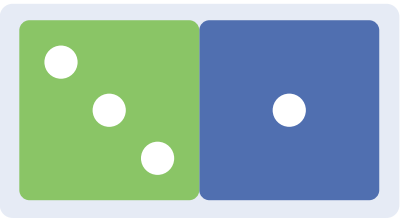

....

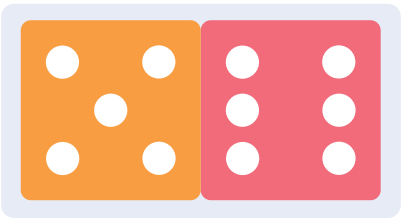

....

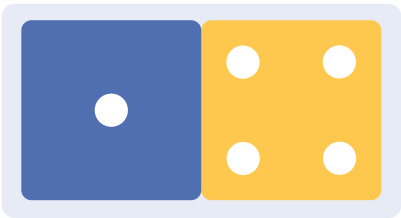

2 Wie viele Würfelaugen musst du auf den zweiten Würfel zeichnen, damit die Lösung stimmt?

7

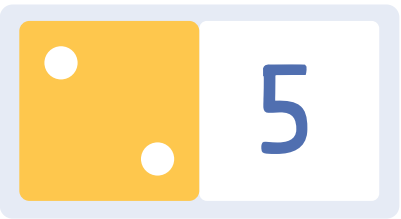

6

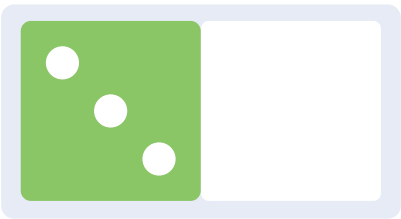

8

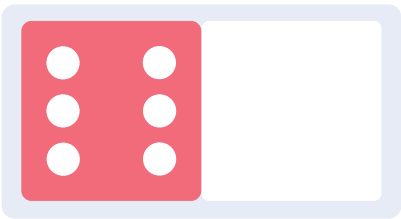

9

5

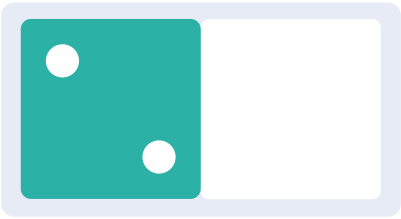

10

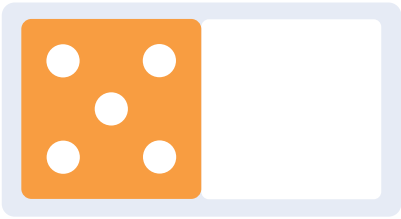

Antworten
Zahlen

Vorschule

Name: .....

1 Zähle die Würfelaugen und schreibe die Zahl auf.

7

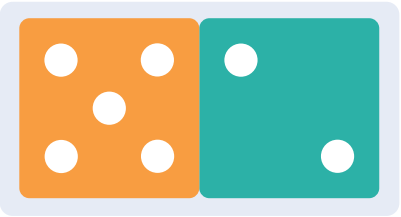

7

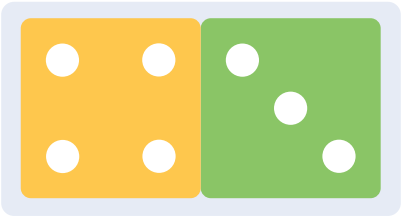

8

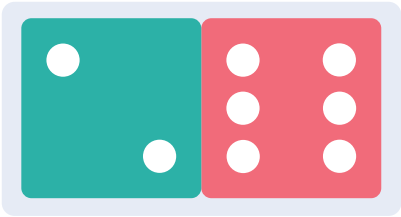

4

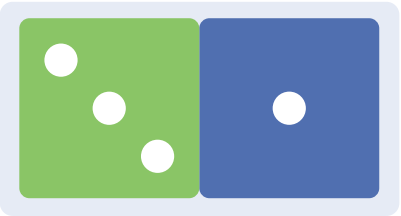

11

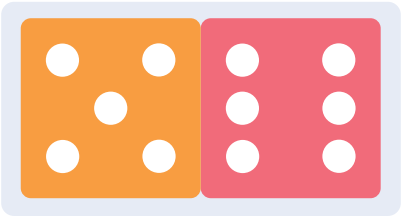

5

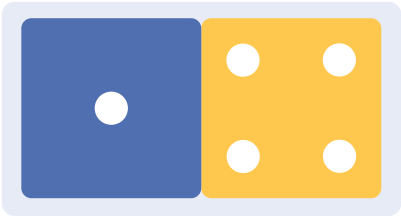

2 Wie viele Würfelaugen musst du auf den zweiten Würfel zeichnen, damit die Lösung stimmt?

7

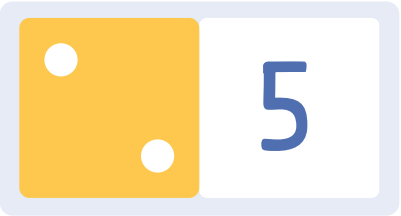

6

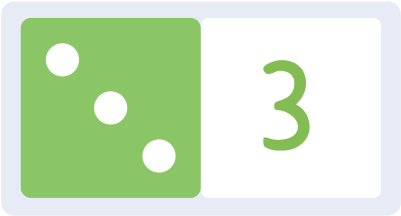

8

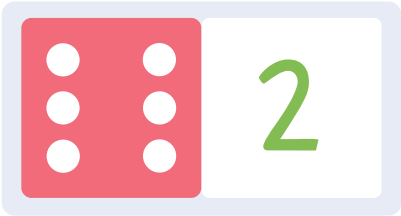

9

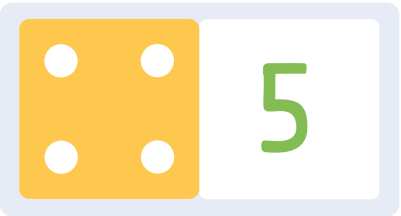

5

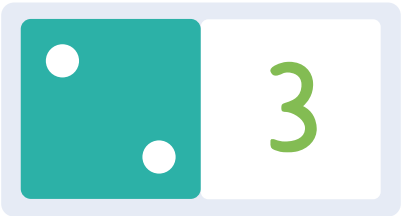

10

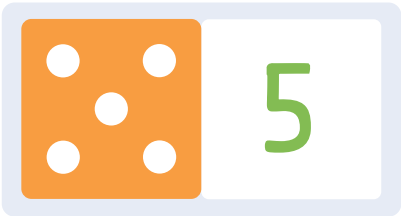