Zahlen

Vorschule

Name: .....

1 Zähle die Würfelaugen und schreibe die Zahl auf.

4

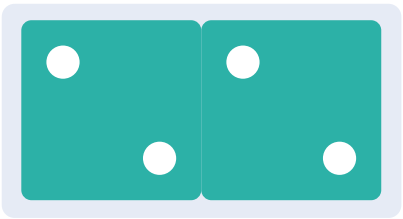

....

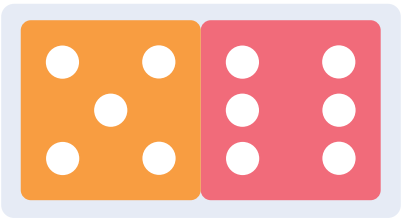

....

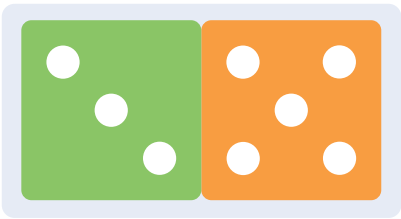

....

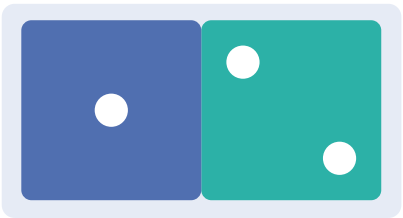

....

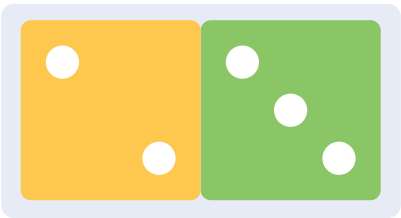

....

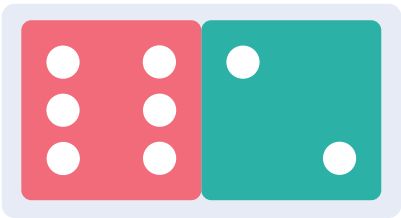

2 Wie viele Würfelaugen musst du auf den zweiten Würfel zeichnen, damit die Lösung stimmt?

8

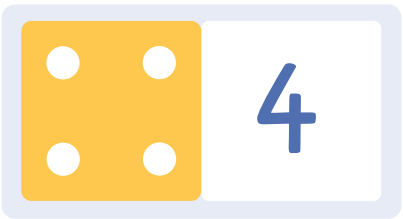

7

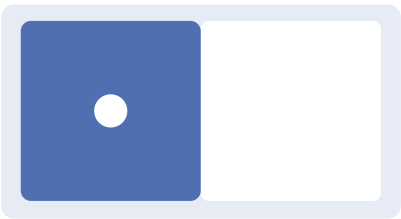

11

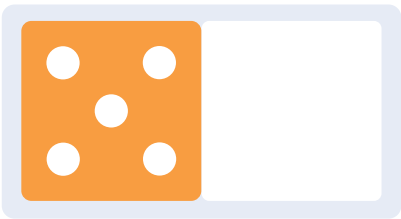

4

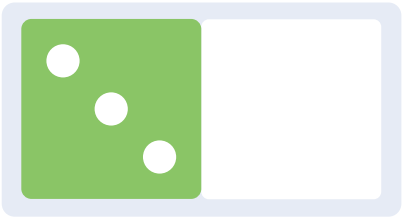

8

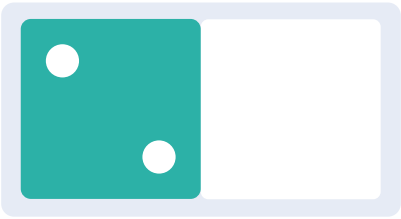

9

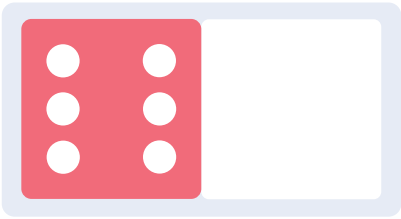

Antworten
Zahlen

Vorschule

Name: .....

1 Zähle die Würfelaugen und schreibe die Zahl auf.

4

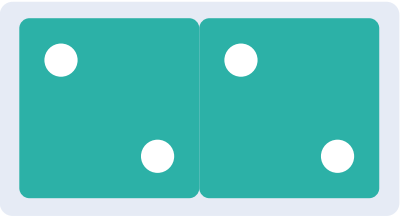

11

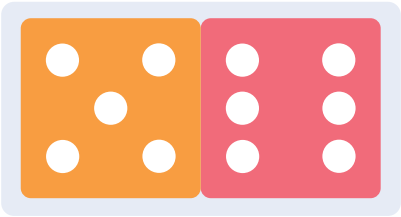

8

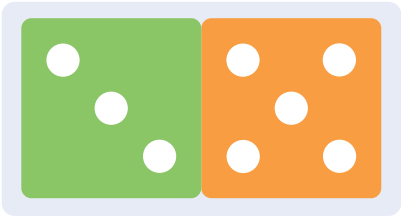

3

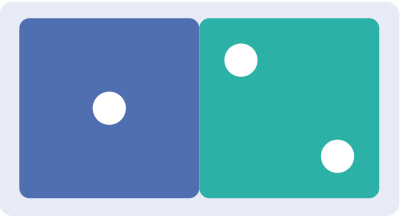

5

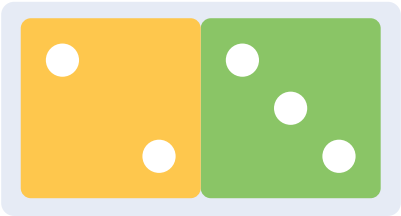

8

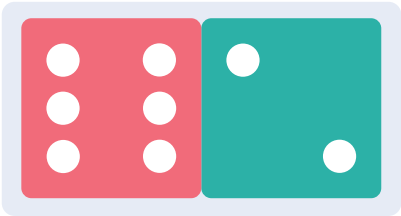

2 Wie viele Würfelaugen musst du auf den zweiten Würfel zeichnen, damit die Lösung stimmt?

8

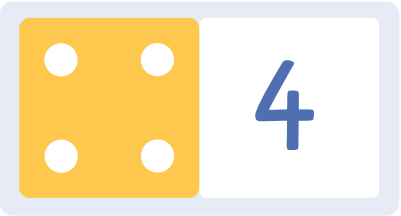

7

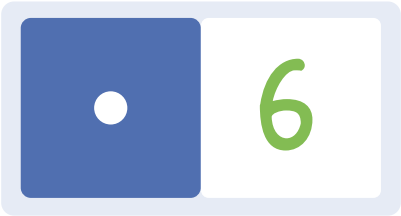

11

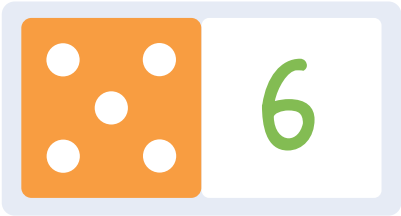

4

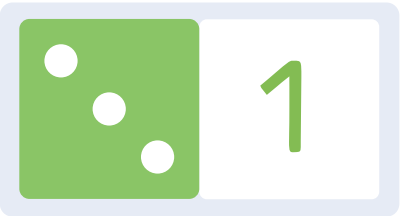

8

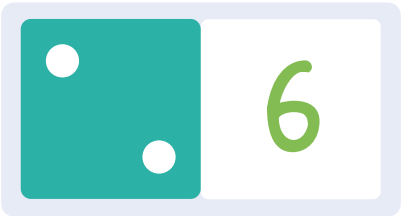

9

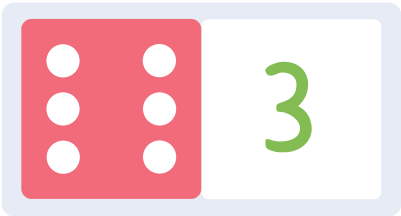