Zahlen

Vorschule

Name: .....

1 Zähle die Würfelaugen und die Schmetterlinge zusammen. Umkreise.

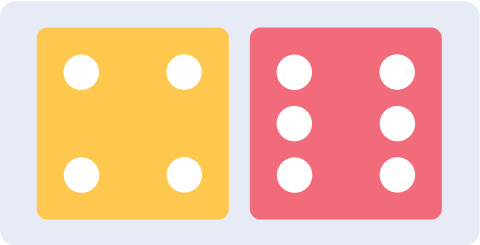

+

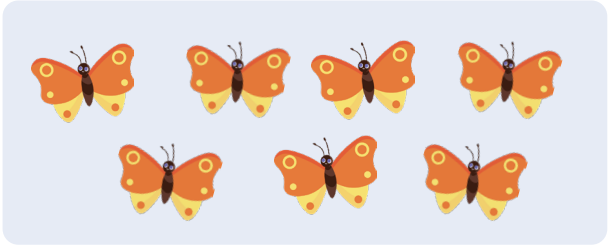

8 15 10 17

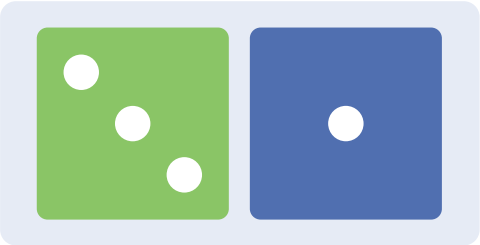

+

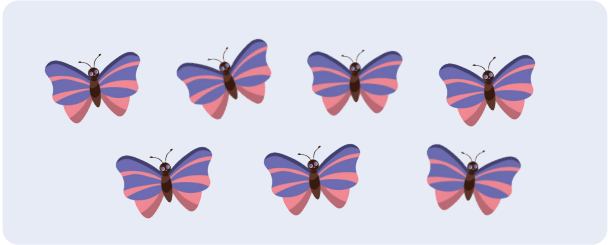

11 10 16 20

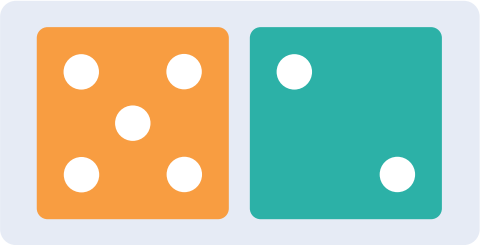

+

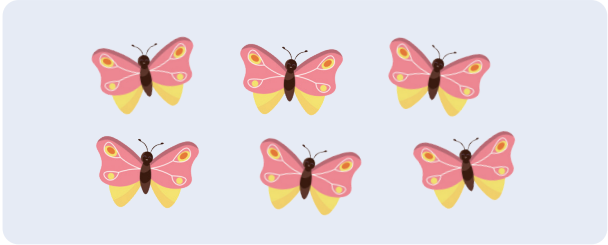

13 5 19 15

Antworten
Zahlen

Vorschule

Name: .....

1

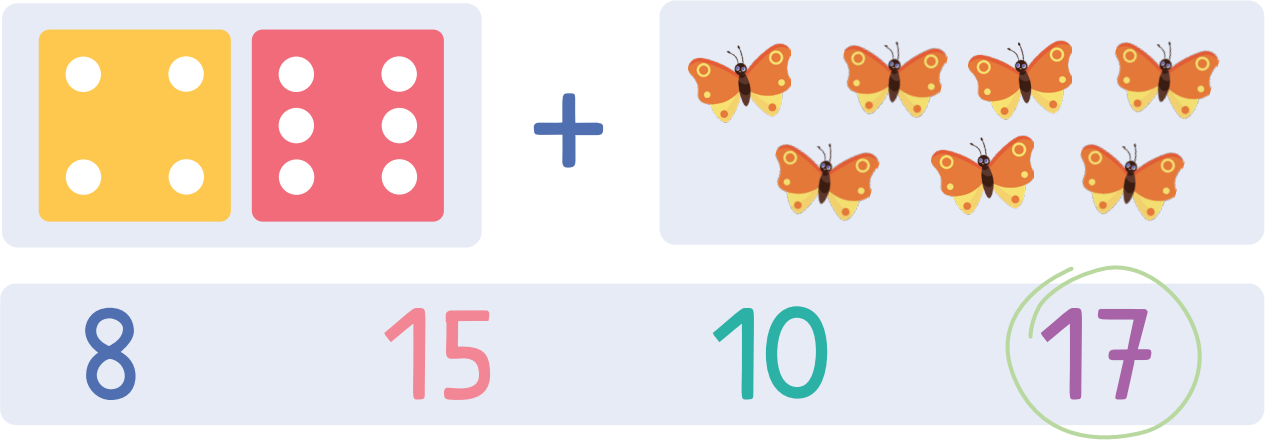

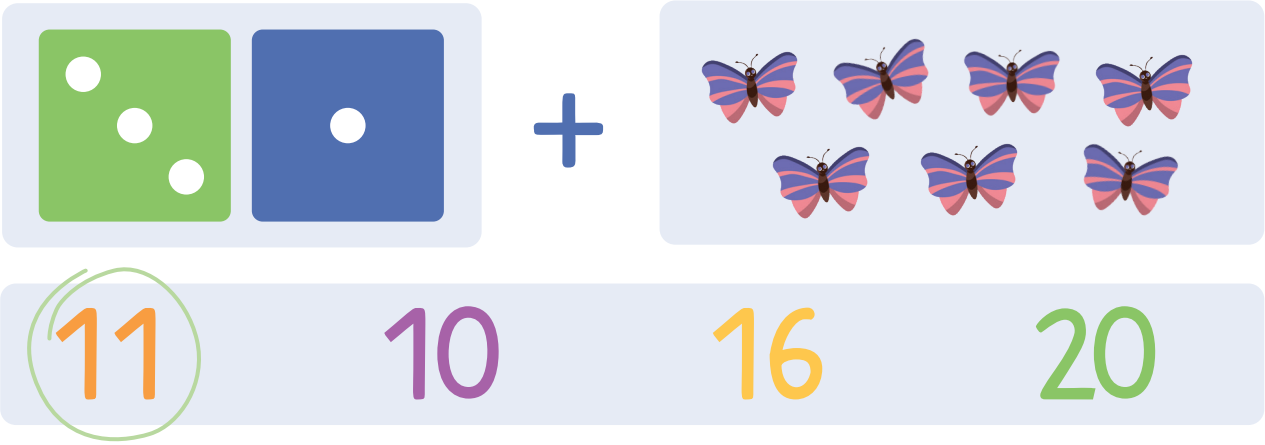

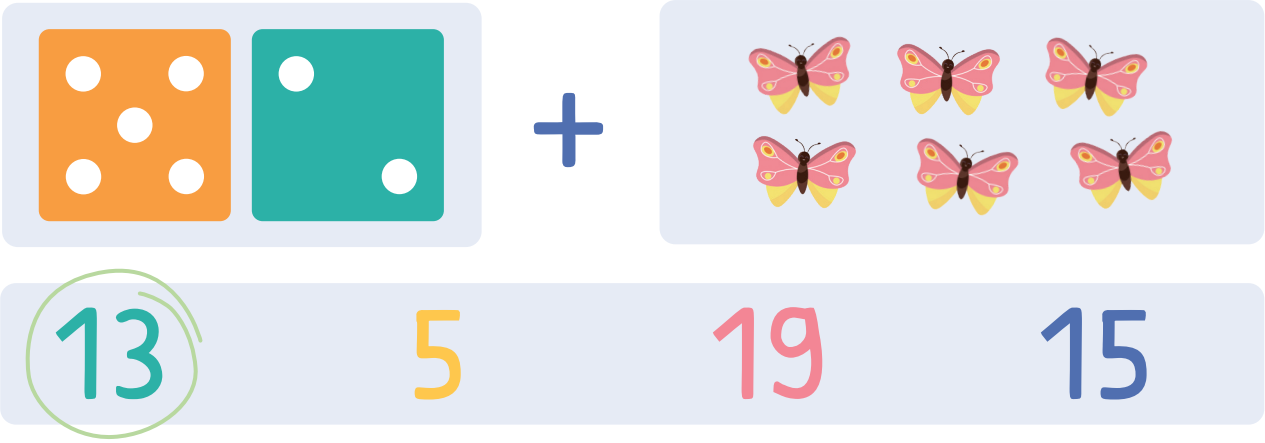

Zähle die Würfelaugen und die Schmetterlinge zusammen. Umkreise.