Zahlen

Vorschule

Name: .....

1 Wie viele Tiere zählst du? Umkreise.

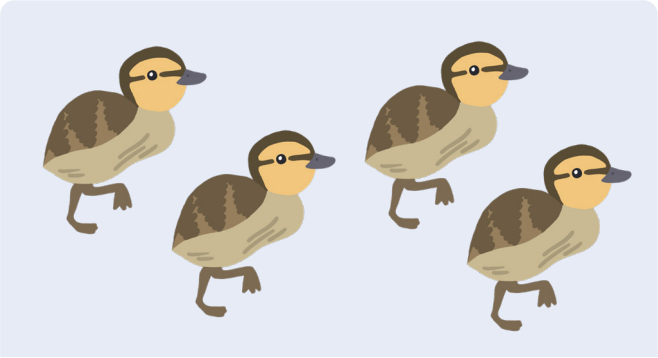

4 1 2

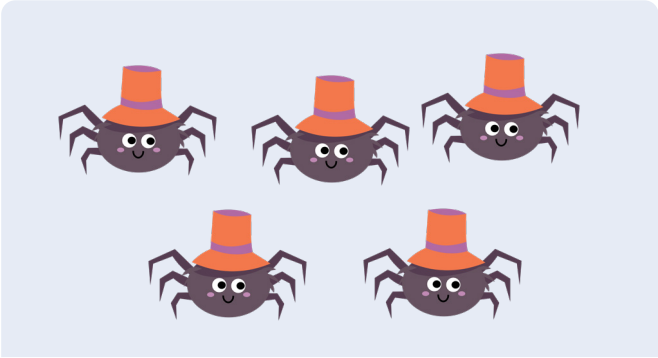

2 3 5

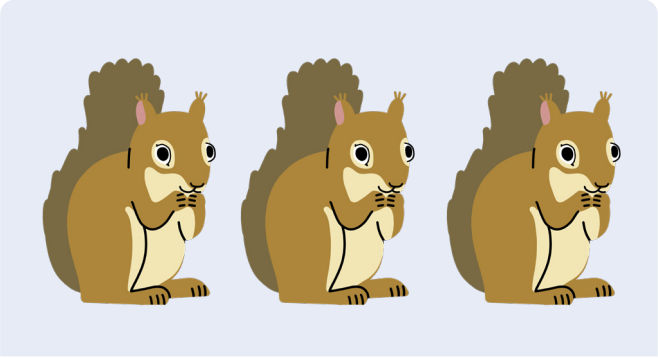

2 5 3

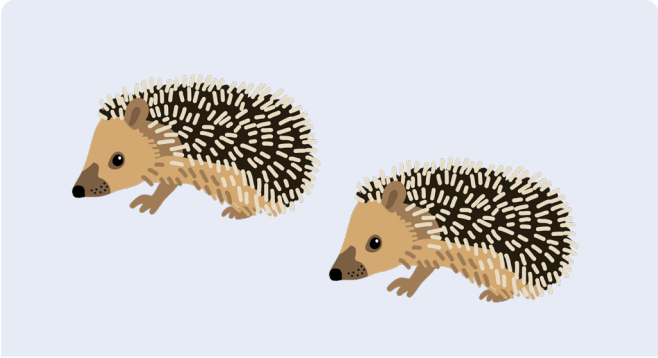

2 1 3

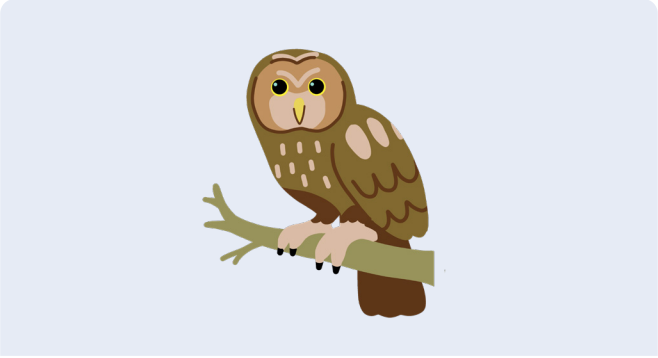

4 1 3

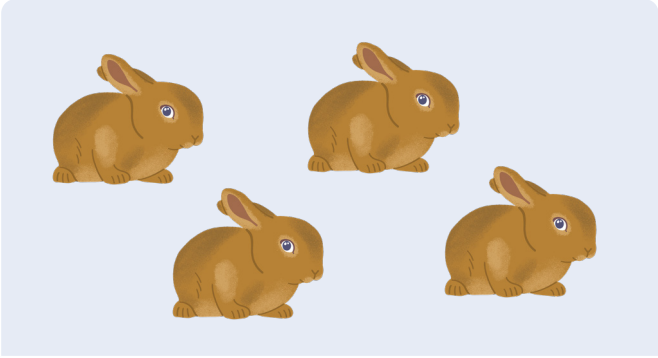

5 4 1

Antworten
Zahlen

Vorschule

Name: .....

1 Wie viele Tiere zählst du? Umkreise.

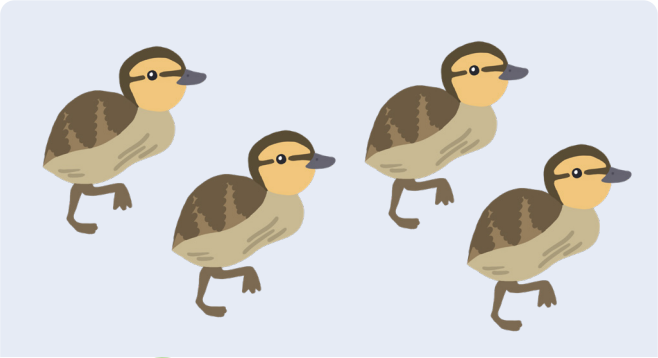

4 1 2

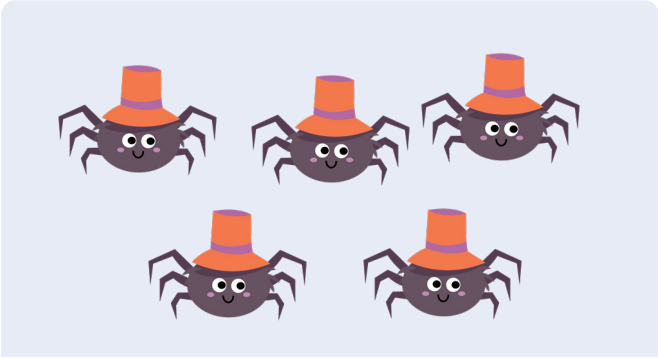

2 3 5

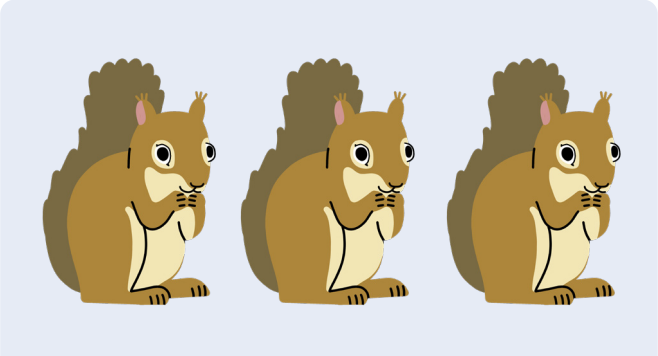

2 5 3

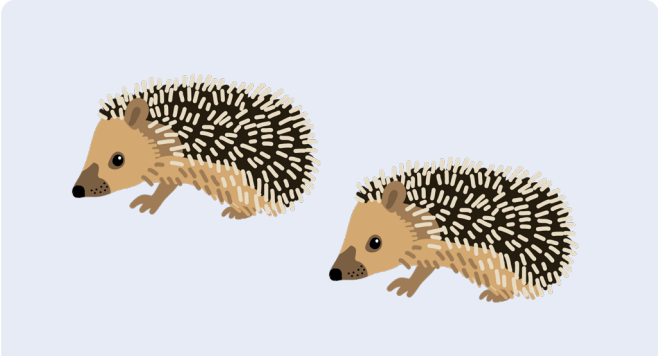

2 1 3

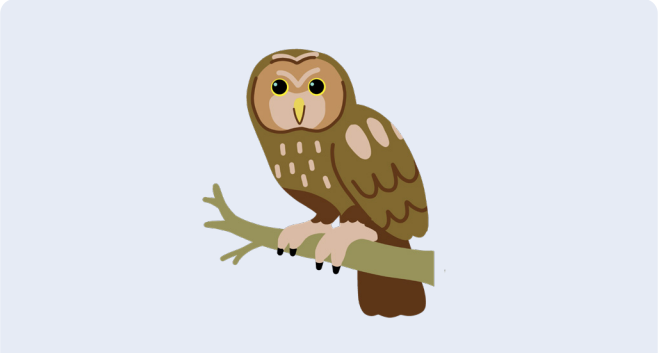

4 1 3

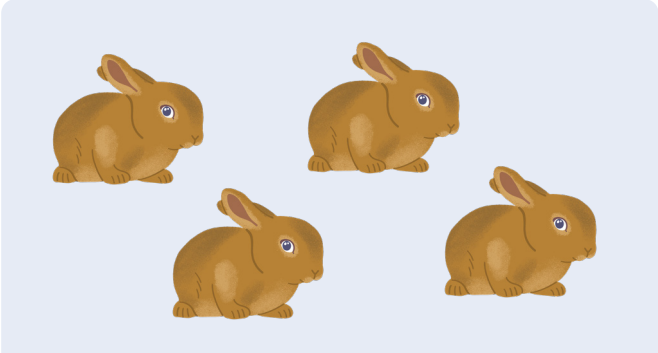

5 4 1